Please make sure that you print this resource at 100% so that all measurements are correct.
To do this, follow the relevant steps below.

Adobe Reader or Adobe Acrobat

- Adobe Reader is a free PDF viewer, from Adobe. To install a copy of Adobe Reader, go to https://get.adobe.com/uk/reader/.
- Once Adobe Reader is installed, open your PDF.
- Go to File>Print.
- Under 'Page Sizing & Handling', select 'Size'.
- From here, make sure that 'Actual Size' is selected.

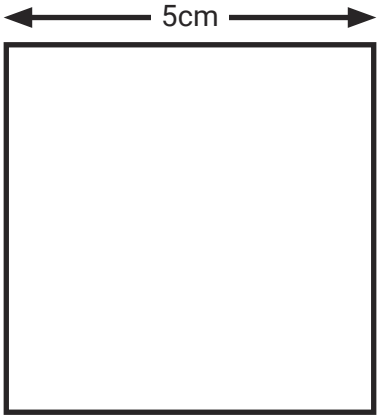

- Print this page as a test, making sure that the shape below is the correct size once printed.
- If the test print is correct, print your PDF.

Foxit Reader

- Go to File>Print.
- Set the 'Scaling' to 'None'.

Measuring Length and Height

To measure length and height in centimetres.

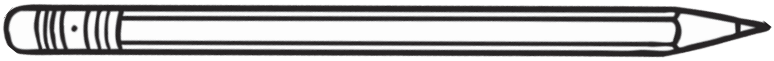

Use the ruler to measure the **length** or **height** of these objects. They are not to scale.

cm

0 1 2 3 4 5 6 7 8 9 10 11 12 13 14 15

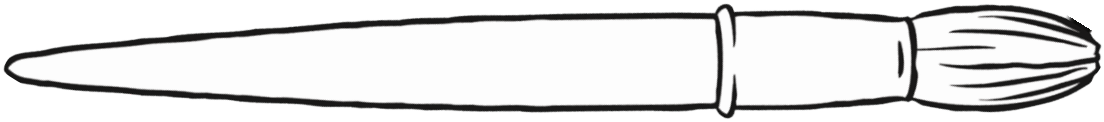

cm

0 1 2 3 4 5 6 7 8 9 10 11 12 13 14 15

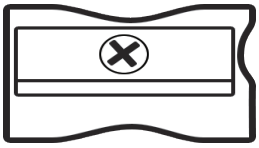

cm

0 1 2 3 4 5 6 7 8 9 10 11 12 13 14 15

cm

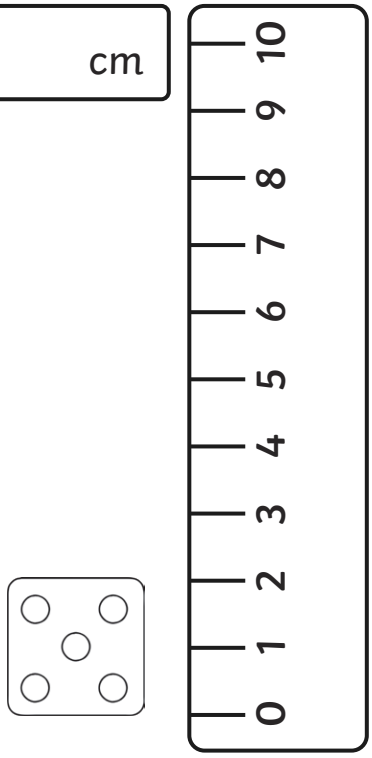

cm

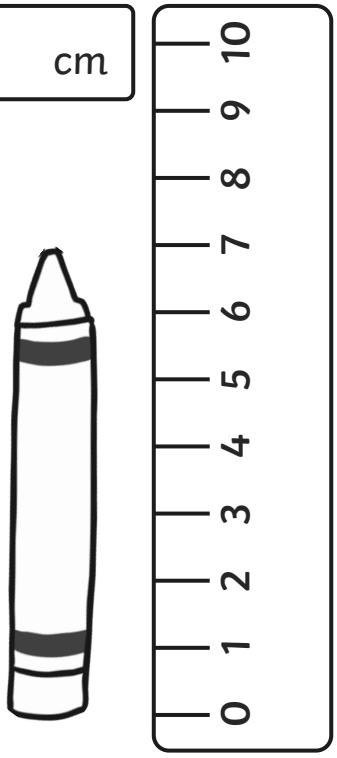

cm

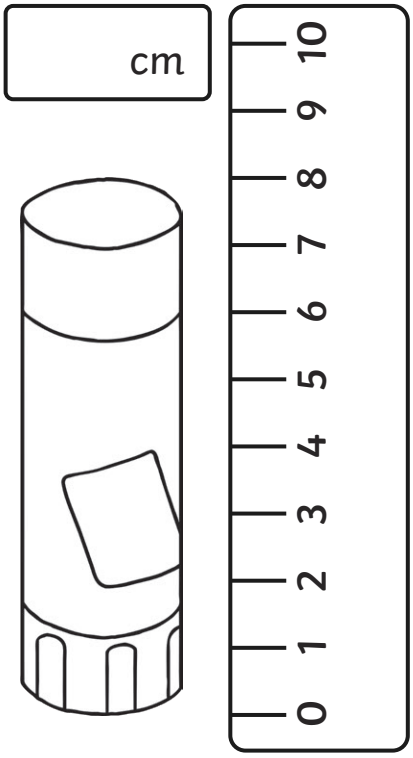

REGENT STUDIES
Focused education on life's walk!
www.regentstudies.com

Use your ruler to measure the **length** of these lines. Remember to write the units (cm) in your answer.

A _____ cm

B _____

C _____

D _____

Finish this sentence:
The **longest** line is _____. The **shortest** line is _____.

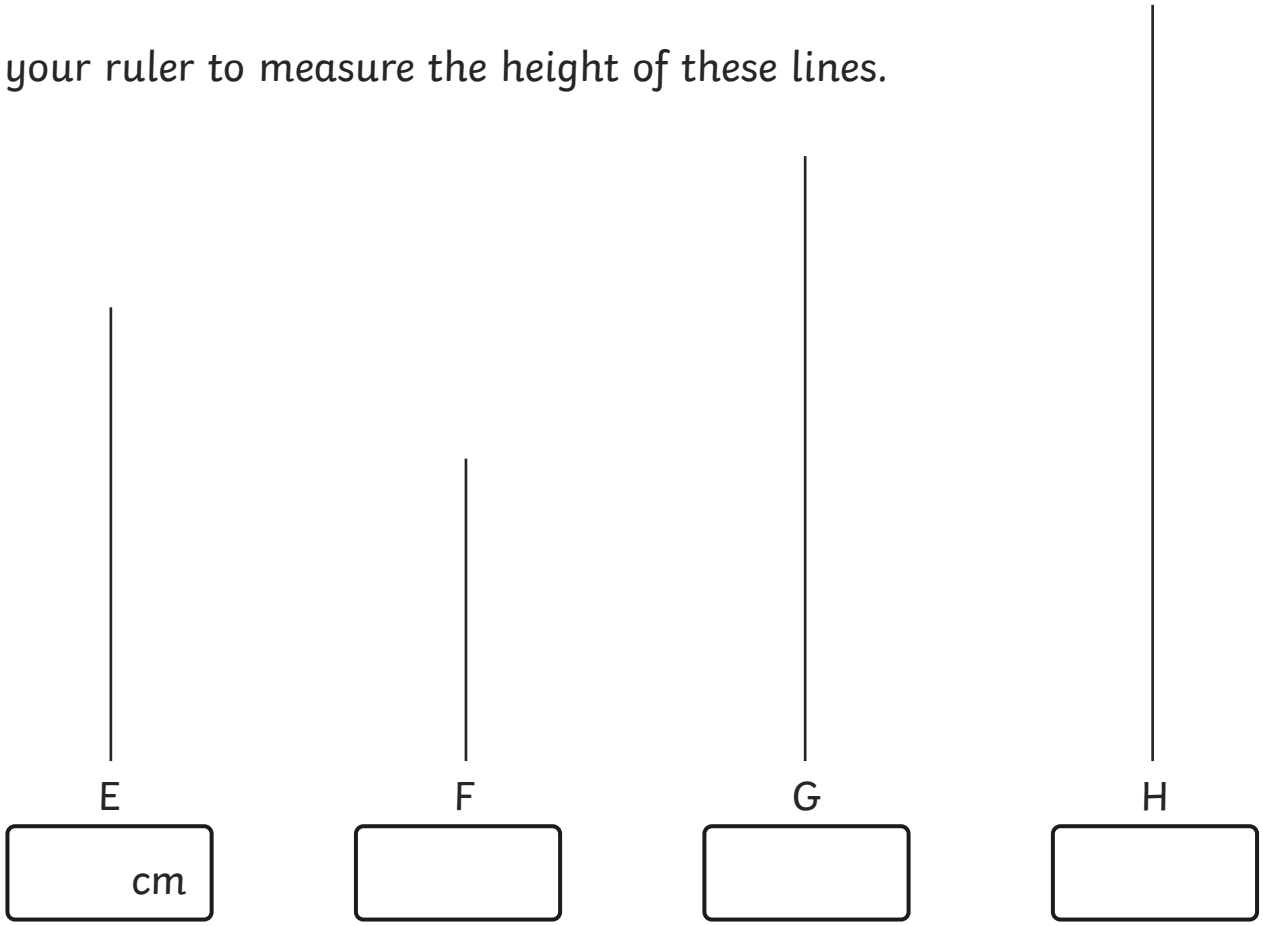

Use your ruler to measure the height of these lines.

Finish this sentence:
The **tallest** line is _____. The **shortest** line is _____.

Measuring Length and Height **Answers**

To measure length and height in centimetres.

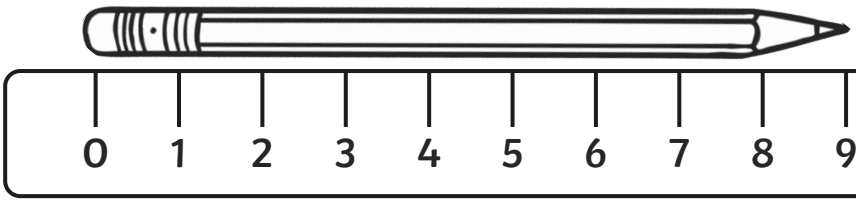

Use the ruler to measure the **length** or **height** of these objects. They are not to scale.

9cm

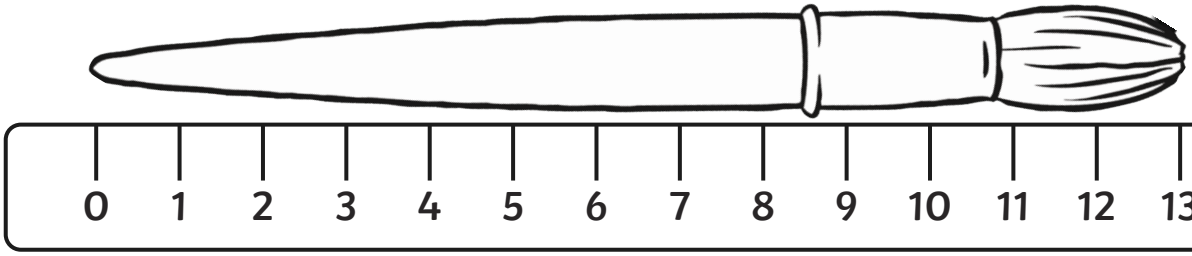

13cm

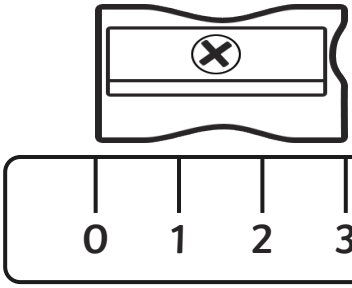

3cm

2cm

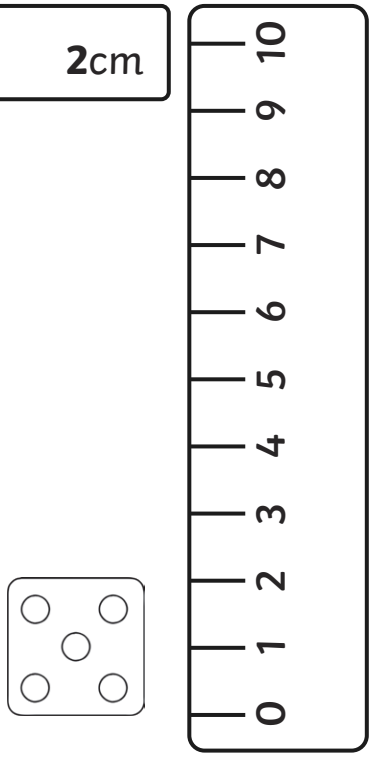

7cm

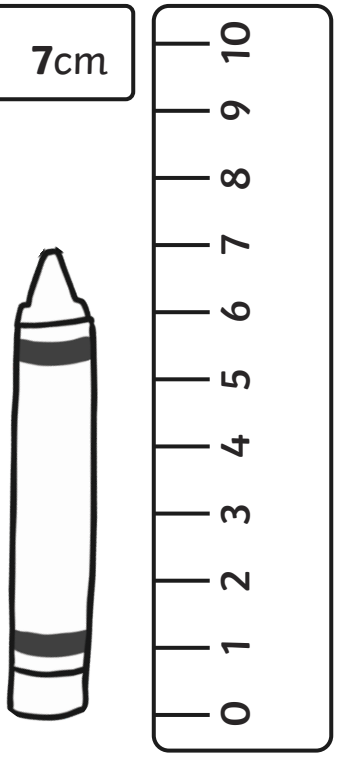

8cm

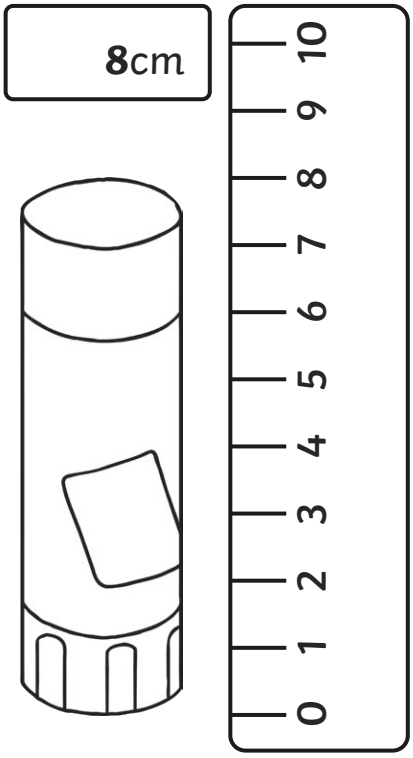

REGENT STUDIES
Focused education on life's walk!
www.regentstudies.com

Use your ruler to measure the **length** of these lines. Remember to write the units (cm) in your answer.

A _____ **5**cm

B _____ **12cm**

C _____ **14cm**

D _____ **11cm**

Finish this sentence:
The **longest** line is **C**. The **shortest** line is **A**.

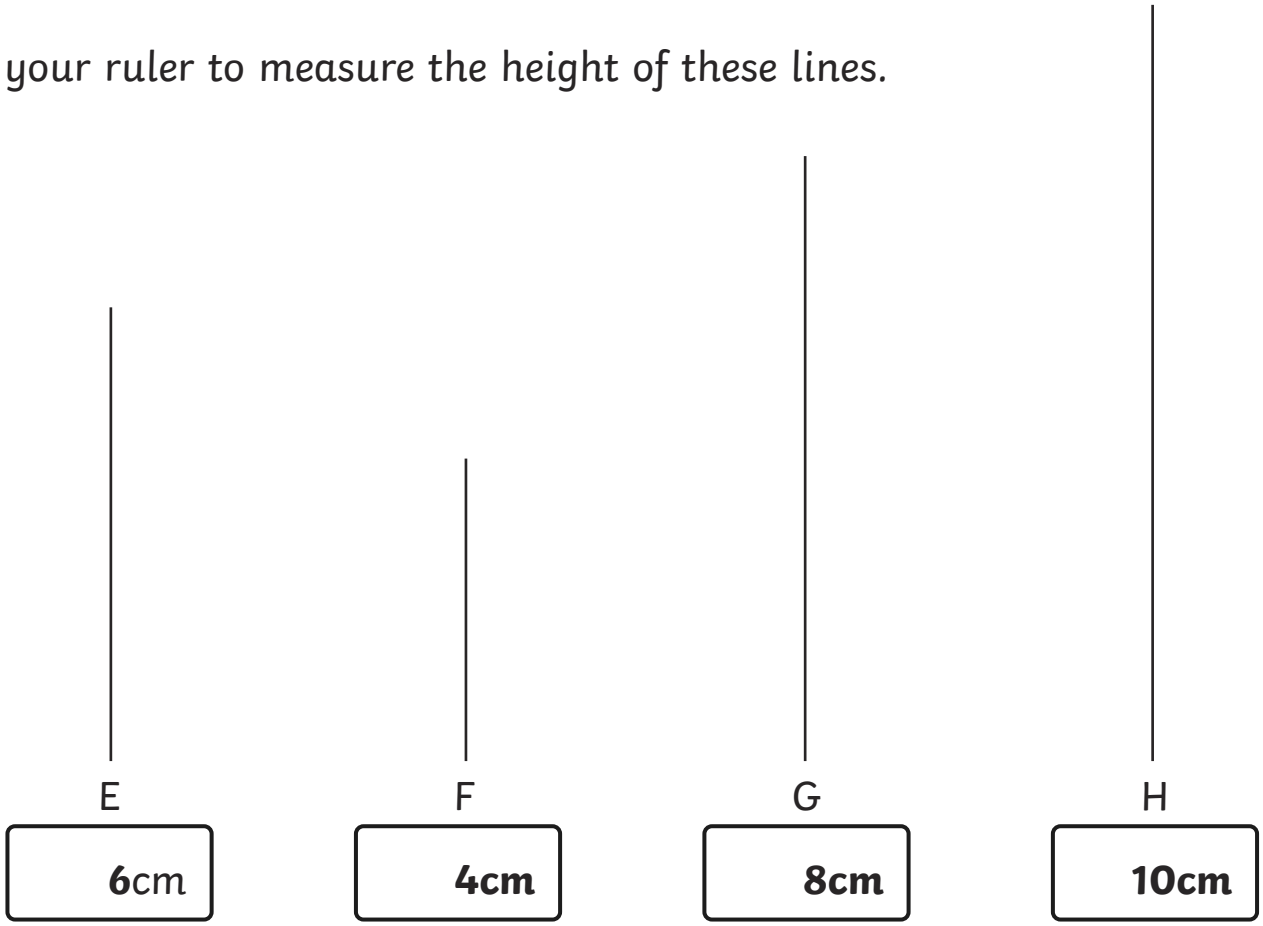

Use your ruler to measure the height of these lines.

Finish this sentence:
The **tallest** line is **H**. The **shortest** line is **F**.

Measuring Length and Height

To measure length and height in centimetres.

Use your ruler to measure the **length** of these lines.

A _____ cm

B _____

C _____

D _____

Finish this sentence:
The **longest** line is _____. The **shortest** line is _____.

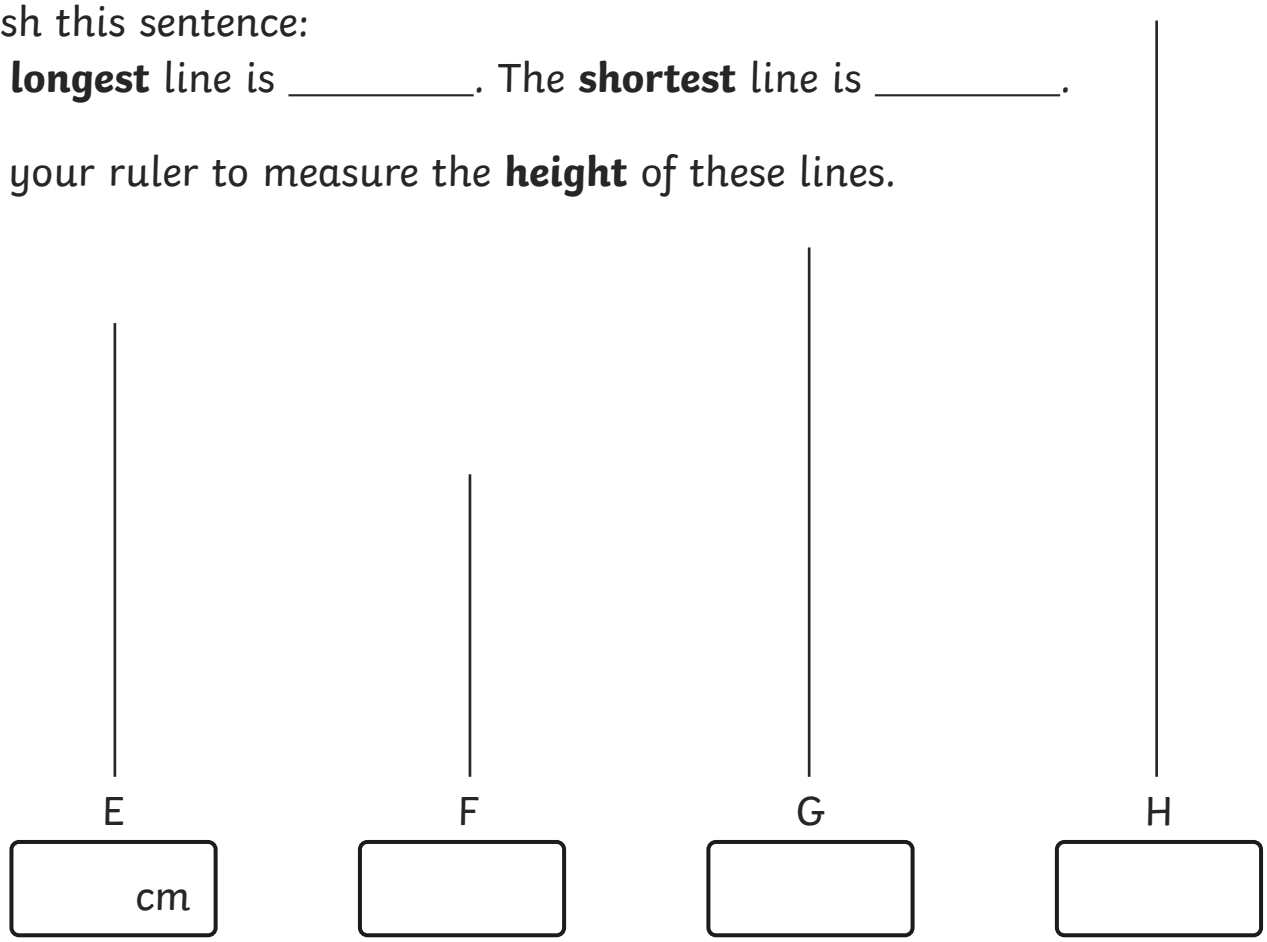

Use your ruler to measure the **height** of these lines.

Finish this sentence:
The **tallest** line is _____. The **shortest** line is _____.

REGENT STUDIES
Focused education on life's walk!
www.regentstudies.com

Use your ruler to find the lengths and heights of these objects. Then, compare the lengths and heights of them.

longer	shorter	taller	the same

Straw A 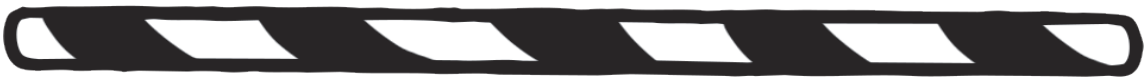

Straw B 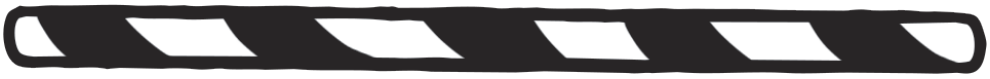

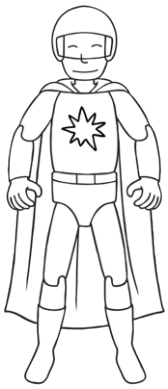

superhero

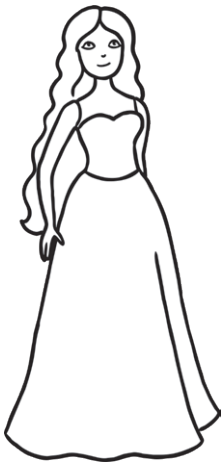

doll

Pencil A 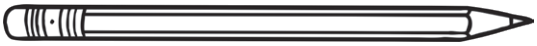

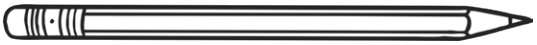

Pencil B

Measuring Length and Height **Answers**

To measure length and height in centimetres.

Use your ruler to measure the **length** of these lines.

A _____ **5**cm

B _____ **12cm**

C _____ **14cm**

D _____ **11cm**

Finish this sentence:
The **longest** line is **C**. The **shortest** line is **A**.

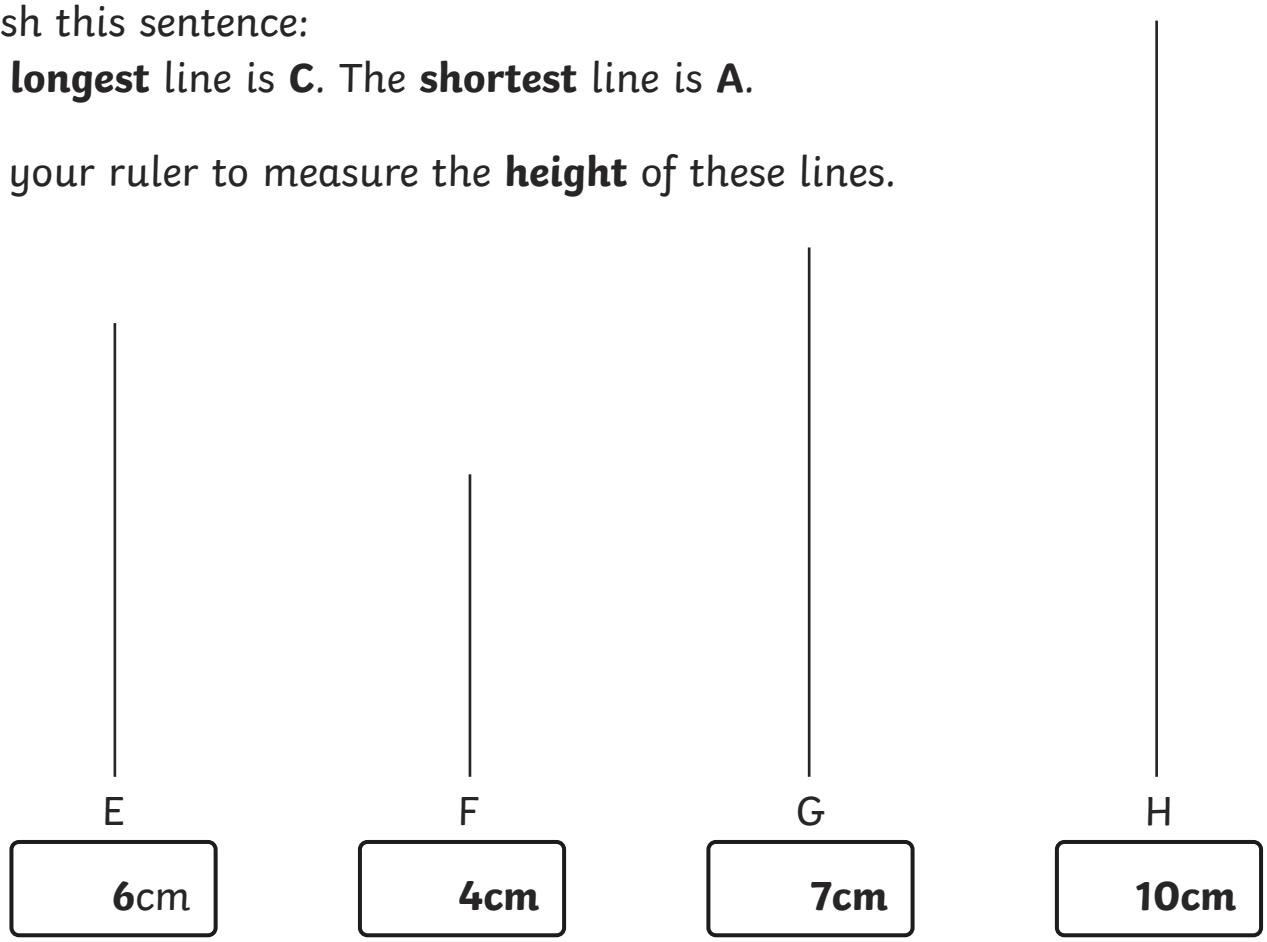

Use your ruler to measure the **height** of these lines.

Finish this sentence:
The **tallest** line is **H**. The **shortest** line is **F**.

Use your ruler to find the lengths and heights of these objects. Then, compare the lengths and heights of them.

longer	shorter	taller	the same

Straw A 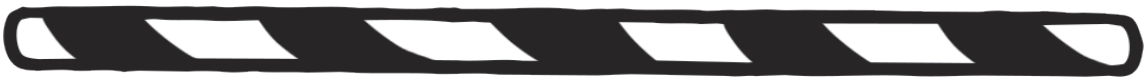

Straw B 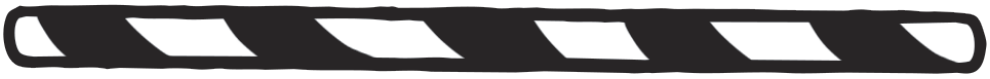

Straw A is 15cm long. Straw B is 13cm long. Straw A is longer than straw B. Straw B is shorter than straw A.

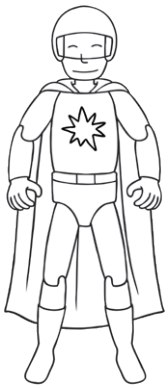

superhero

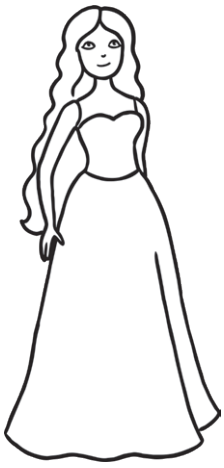

doll

The doll is 6cm tall. The superhero is 5cm tall. The doll is taller than the superhero. The superhero is shorter than the doll.

Pencil A 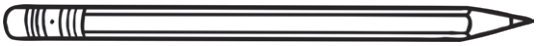

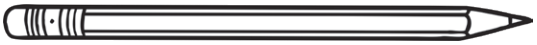

Pencil B

Both pencils are 7cm. They both have the same length.

Measuring Length and Height

To measure length and height in centimetres.

Use your ruler to measure the **longest** and **shortest** lines.

A _____

B _____

C _____

D _____

The **longest** line is _____, it is _____ long.

The **shortest** line is _____, it is _____ long.

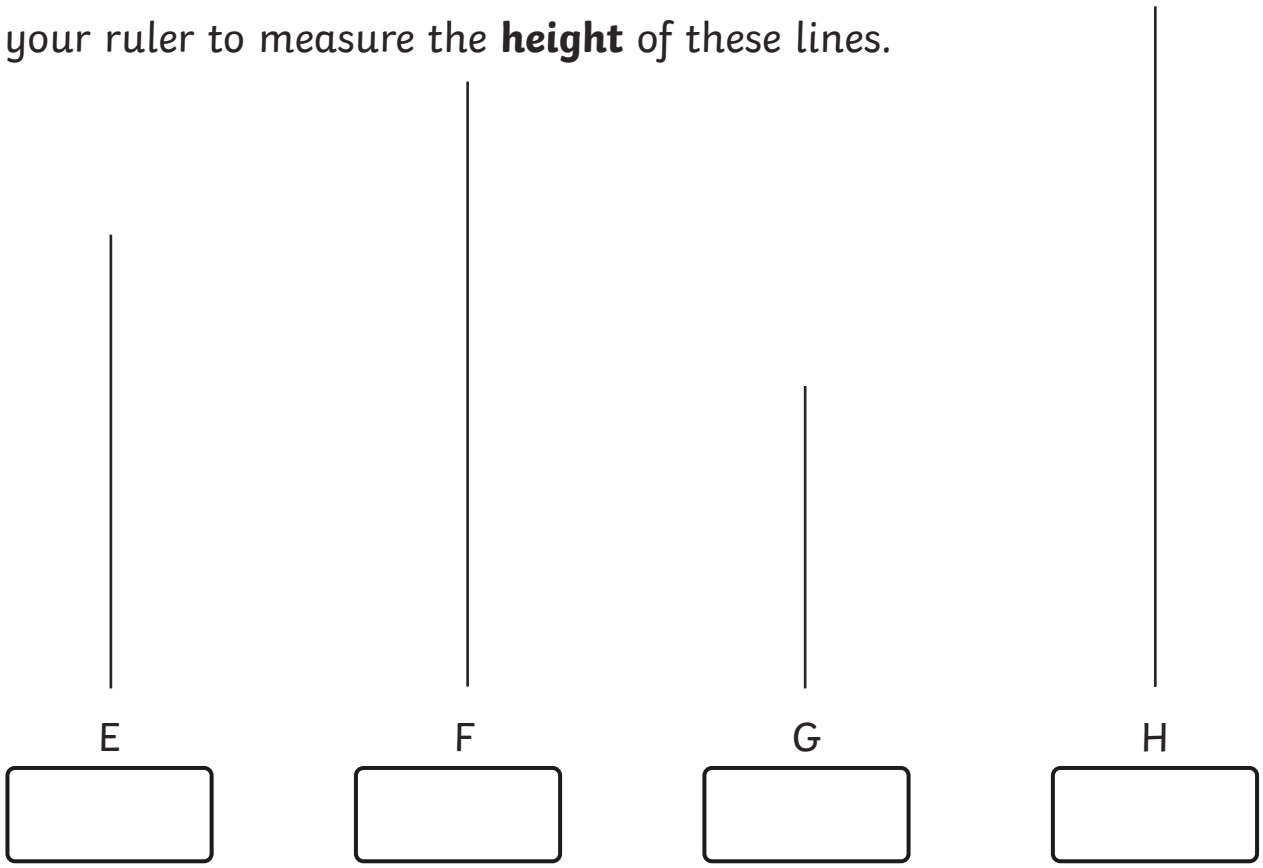

Use your ruler to measure the **height** of these lines.

Order the lines from **shortest** to **tallest**. _____

Measure the length of these objects. Tick the 2 that are the same length.

A 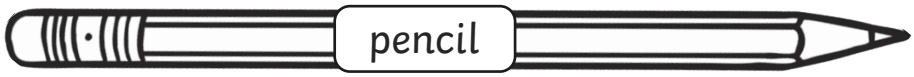

cm

B 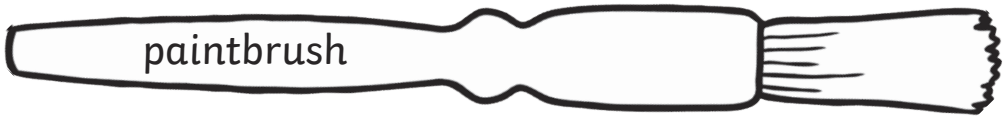

cm

C 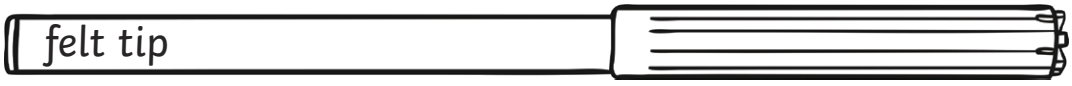

cm

D 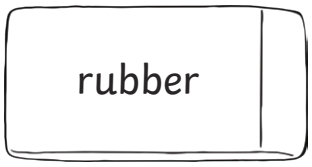

cm

E paperclip 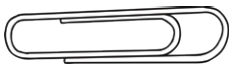

cm

G 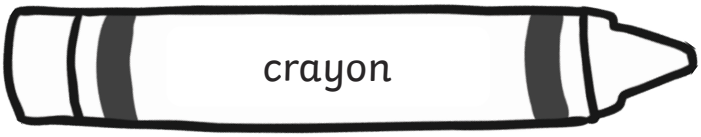

cm

F 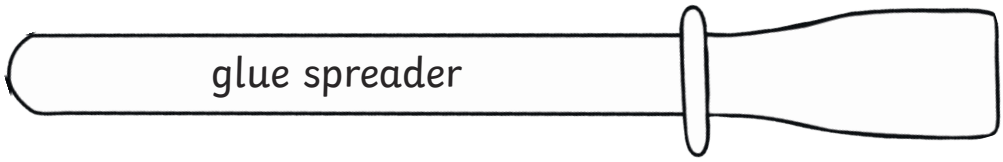

cm

The longest object is the _____.

The shortest object is the _____.

Which object is 9cm long? _____.

Measuring Length and Height **Answers**

To measure length and height in centimetres.

Use your ruler to measure the **longest** and **shortest** lines.

A _____

B _____

C _____

D _____

The **longest** line is **D**, it is **8cm** long.

The **shortest** line is **A**, it is **5cm** long.

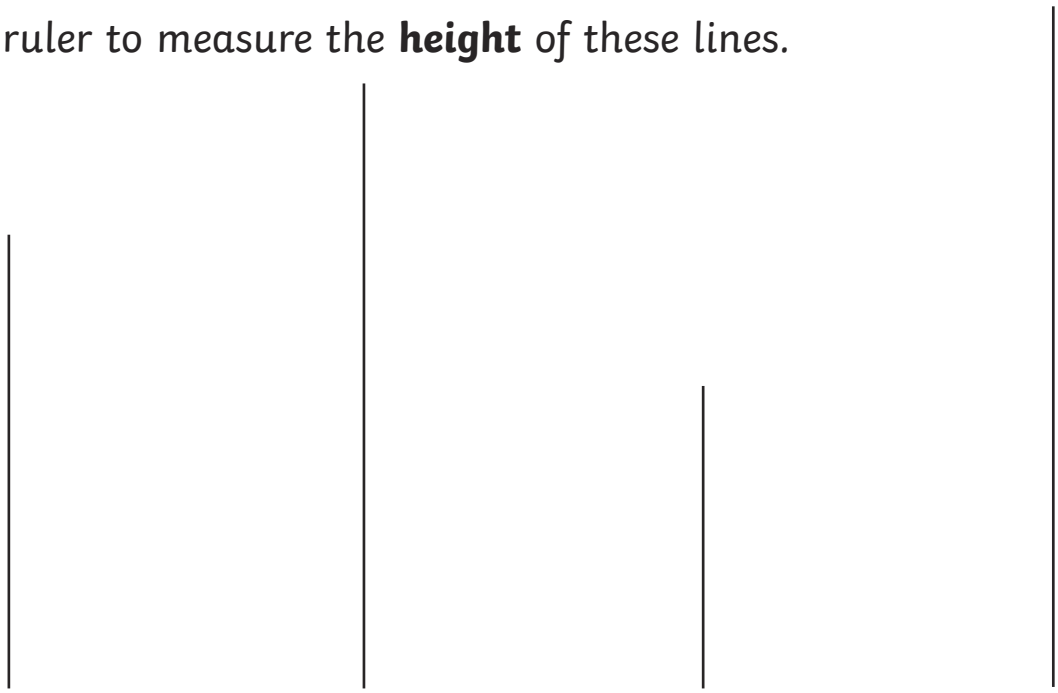

Use your ruler to measure the **height** of these lines.

E	F	G	H
6cm	**8cm**	**4cm**	**9cm**

Order the lines from **shortest** to **tallest**. **G, E, F, H**

Measure the length of these objects. Tick the 2 that are the same length.

A 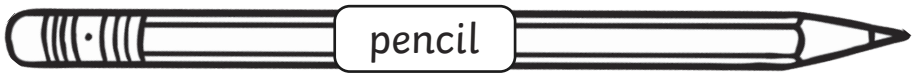

12cm

B 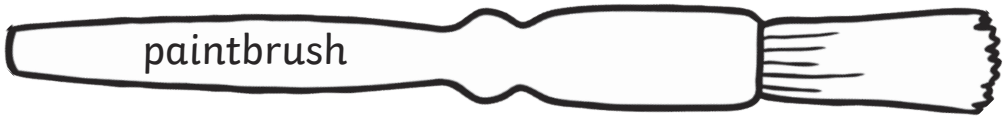

✓ **13**cm

C 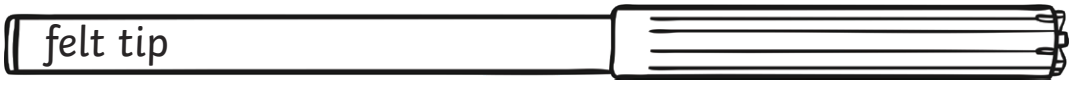

14cm

D 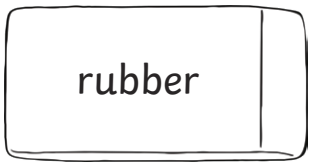

4cm

E 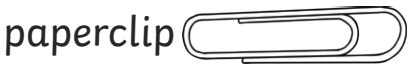

3cm

G 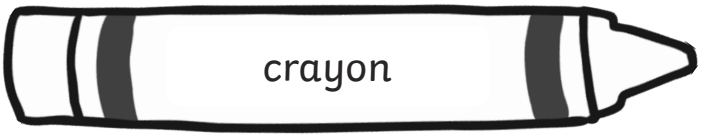

9cm

F 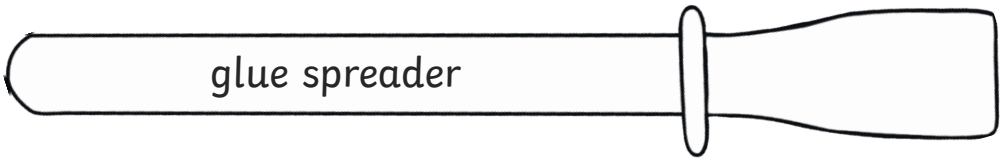

✓ **13**cm

The longest object is the **felt tip**.

The shortest object is the **paperclip**.

Which object is 9cm long? **The crayon**.